Name: _____ Date: _____

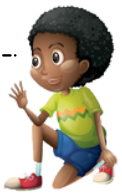

2D Shapes - Counting Sides

The first one is done for you.

	Name	sides
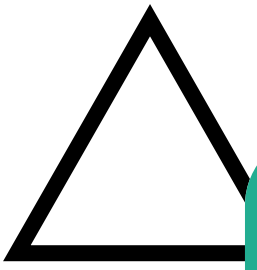		
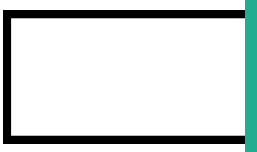		
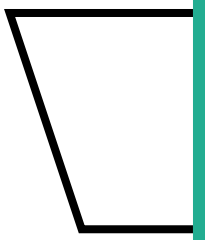		
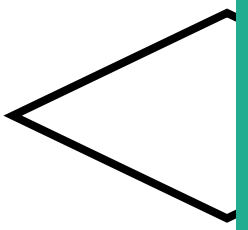		
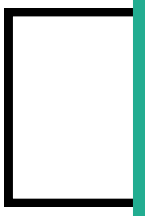		
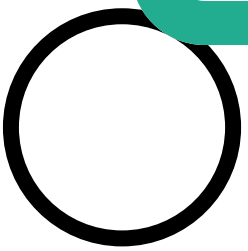		

PREVIEW

Gain unlimited access to a large collection of interactive digital and print Maths resources

If you are a member, please login to download this worksheet

If you are NOT a member, please sign up to gain complete access

www.skoolmaths.com

ANSWERS

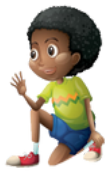

2D Shapes - Counting Sides

Name	sides
Triangle	3
Circle	1

PREVIEW

Gain unlimited access to a large collection of interactive digital and print Maths resources

If you are a member, please login to download this worksheet

If you are NOT a member, please sign up to gain complete access

www.skoolmaths.com