Name:_____ Date:_____

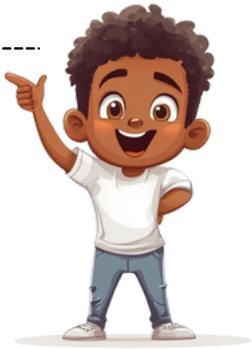

Counting Sides and Corners

Complete the table:

S.No	Shapes	Names	Number of sides	Number of corners
1				
2				
3				
4				
5				
6				
7				
8				
9				
10				

PREVIEW

Gain unlimited access to a large collection of interactive digital and print Maths resources

NOT a member? please sign up to gain complete access

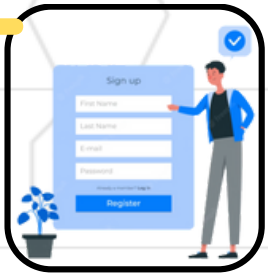

If you are a member, please login to download this worksheet

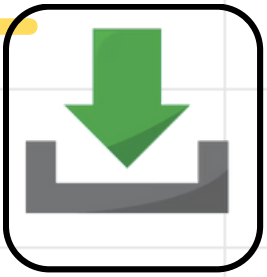

Counting Sides and Corners

Answers

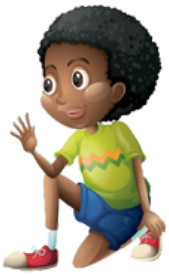

Complete the table:

S.No	Shapes	Names	Number of sides	Number of corners
1		Square	4	4
2		Rectangle	4	4
3		Triangle	3	3
4		Pentagon	5	5
5		Hexagon	6	6
6		Octagon	8	8
7		Parallelogram	4	4
8		Trapezoid	4	4
9		Rhombus	4	4
10		Kite	4	4

PREVIEW

Gain unlimited access to a large collection of interactive digital and print Maths resources

NOT a member? please sign up to gain complete access

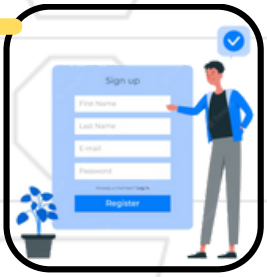

If you are a member, please login to download this worksheet

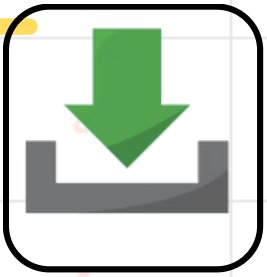