Name: Date:

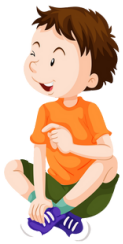

Block Diagrams Activity Cards

Mrs Craig was making a block diagram of the favourite drinks of students in her class.

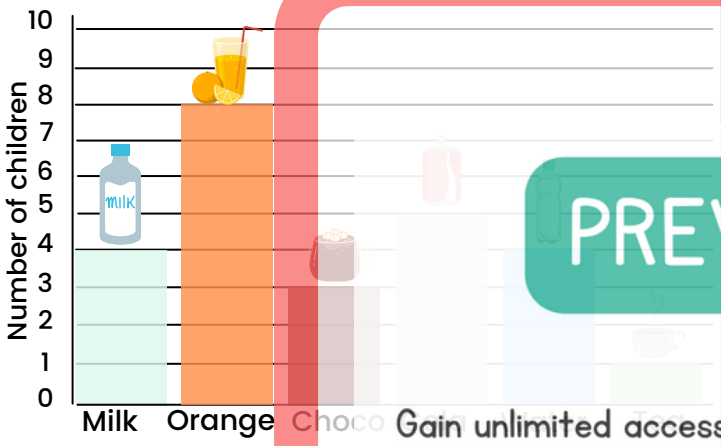

How many students chose water?

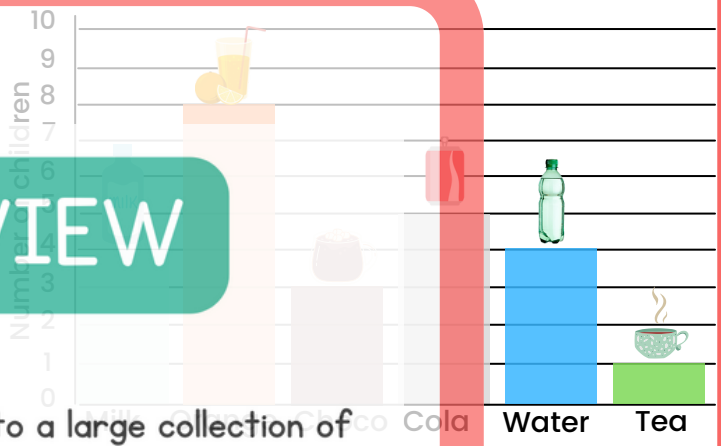

What is the most common drink?

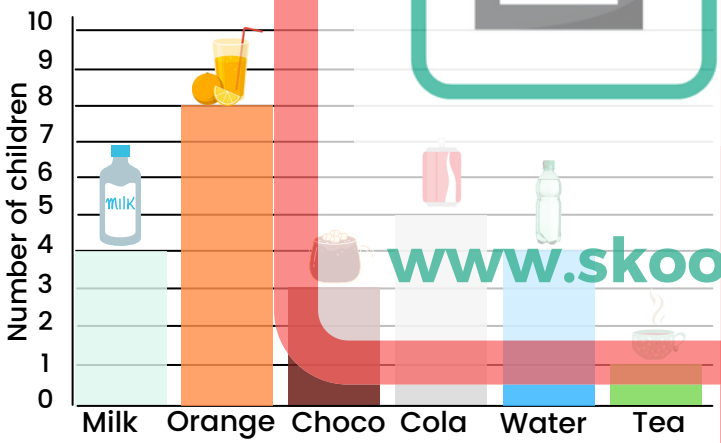

How many students chose orange?

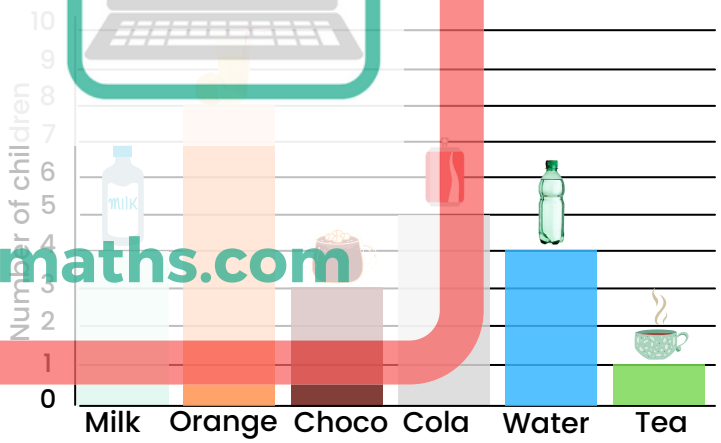

How many more students chose cola than tea?

PREVIEW

Gain unlimited access to a large collection of interactive digital and print Maths resources

If you are a member, please login to download this worksheet

If you are NOT a member, please sign up to gain complete access

www.skoolmaths.com

Name: Date:

Block Diagrams Activity Cards

Answer Key

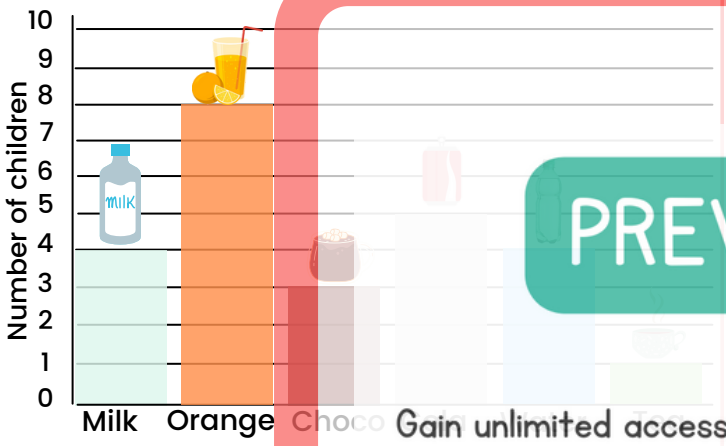

How many students chose water?

4

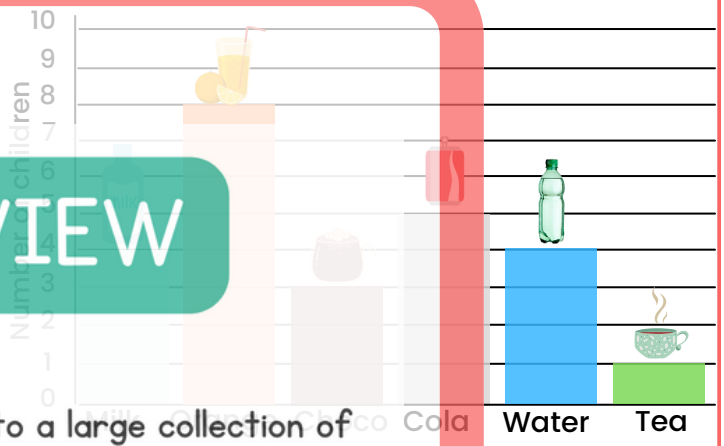

What is the most common drink?

Orange

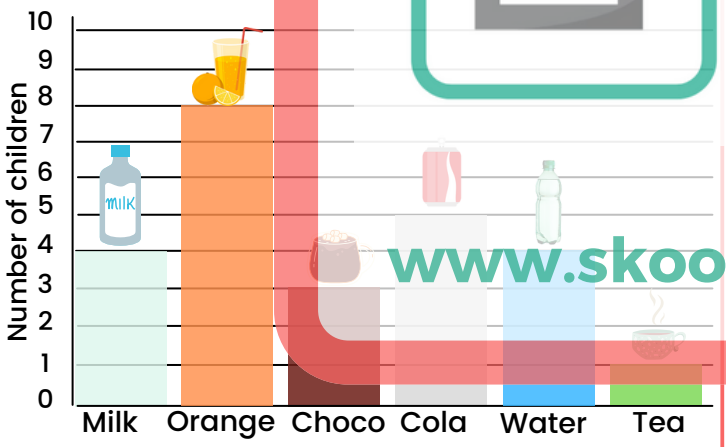

How many students chose orange?

8

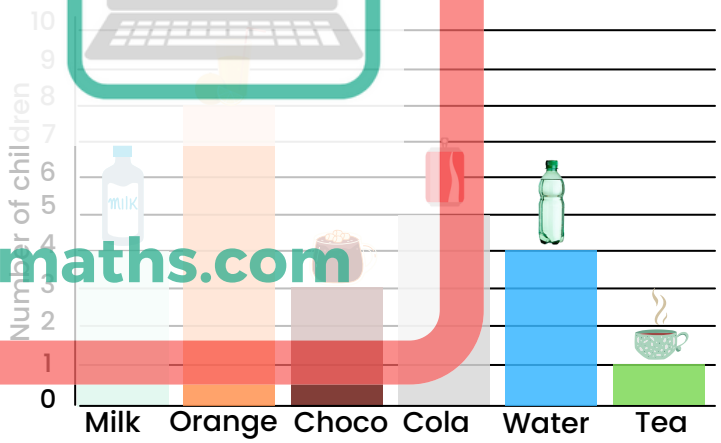

How many more students chose cola than tea?

4

PREVIEW

Gain unlimited access to a large collection of interactive digital and print Maths resources

If you are a member, please login to download this worksheet

If you are NOT a member, please sign up to gain complete access

www.skoolmaths.com

Name: Date:

Block Diagrams Activity Cards

Mrs Craig was making a block diagram of the favourite drinks of students in her class.

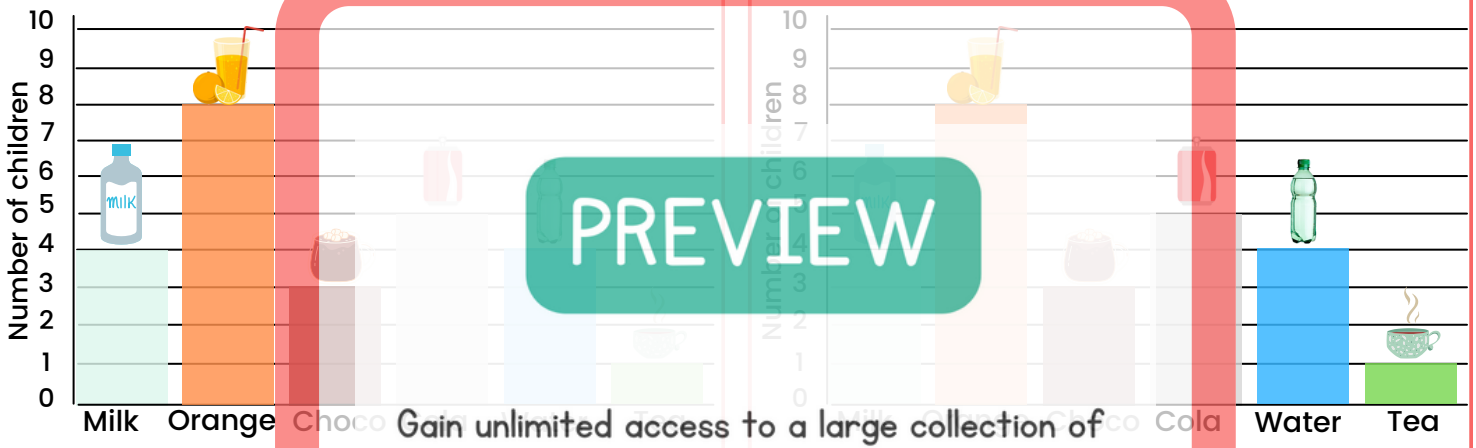

Which drink is the least favourite?

How many students are there altogether?

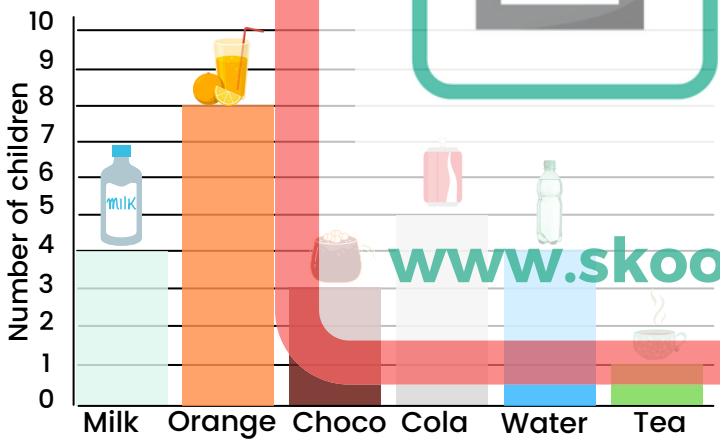

Which drink was chosen by just 3 students?

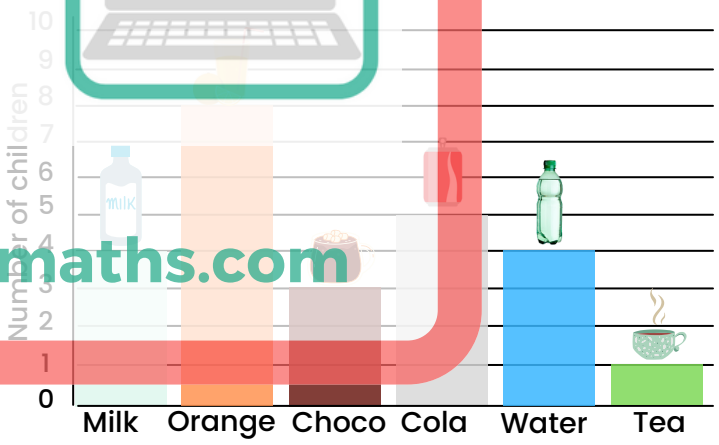

How many less chose water than juice?

PREVIEW
Gain unlimited access to a large collection of interactive digital and print Maths resources
If you are a member, please login to download this worksheet
If you are NOT a member, please sign up to gain complete access
www.skoolmaths.com

Name: Date:

Block Diagrams Activity Cards

Answer Key

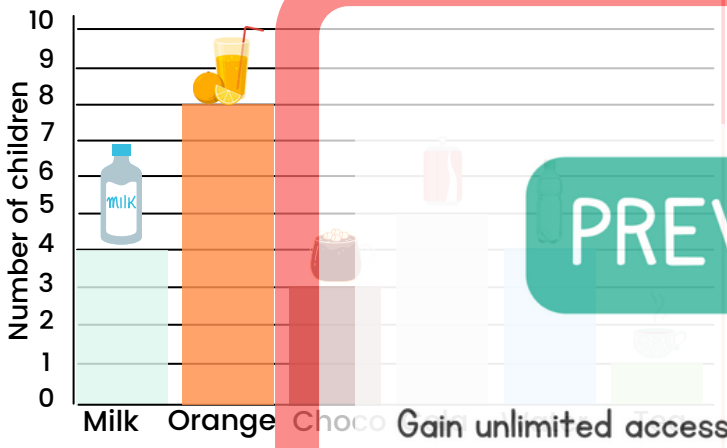

Which drink is the least favourite?

Tea

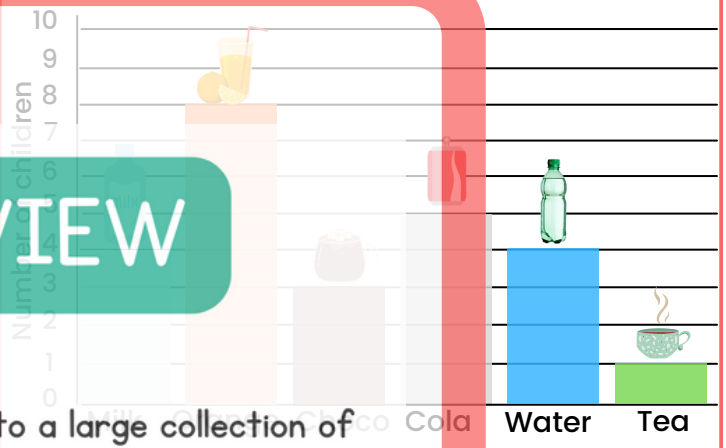

How many students are there altogether?

25

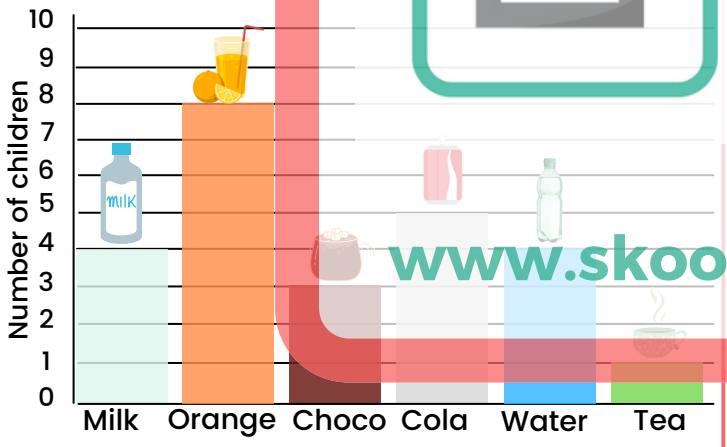

Which drink was chosen by just 3 students?

Choco

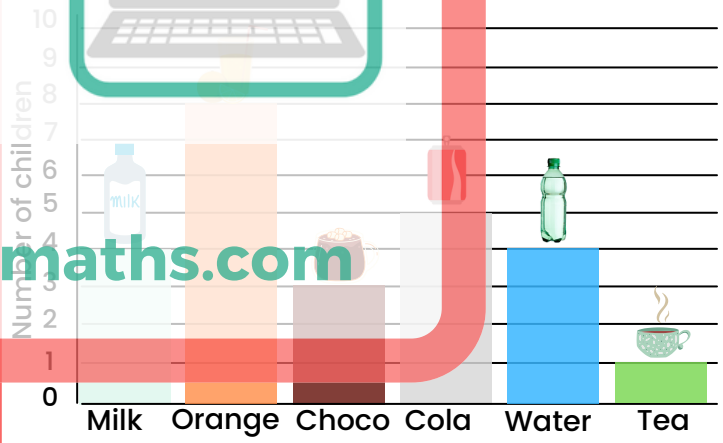

How many less chose water than juice?

4

PREVIEW
Gain unlimited access to a large collection of interactive digital and print Maths resources
If you are a member, please login to download this worksheet
If you are NOT a member, please sign up to gain complete access
www.skoolmaths.com

Name: Date:

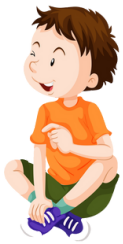

Block Diagrams Activity Cards

Leslie was making a block diagram of the fruits sold in her store.

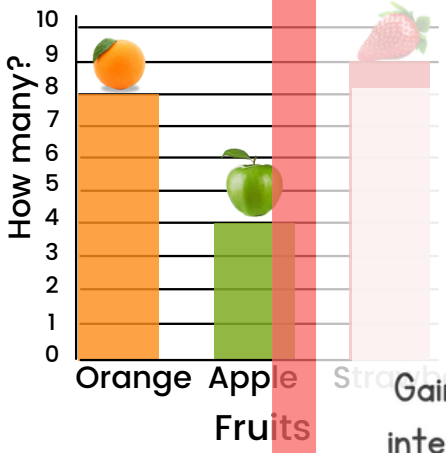

Which food got the least sale?

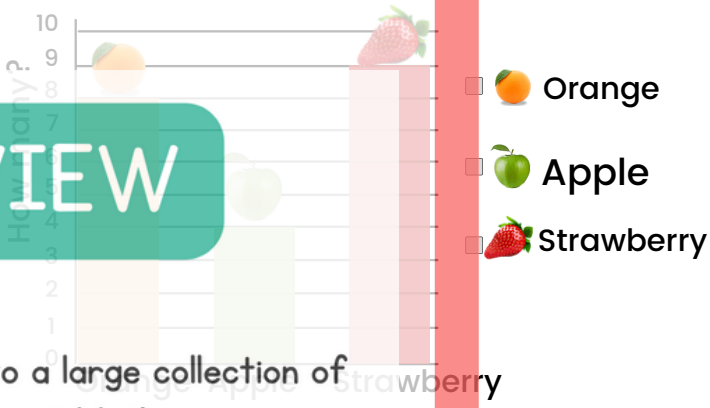

Which food got the most sale?

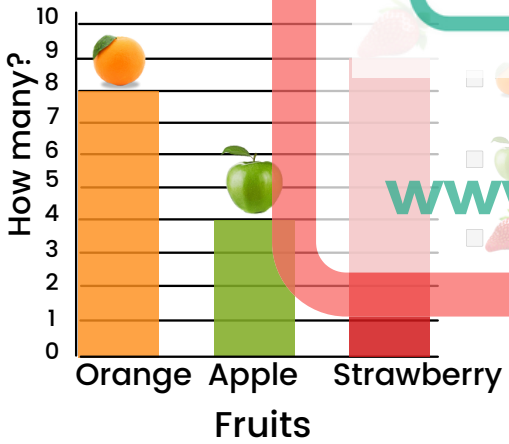

Which food got 8 sales?

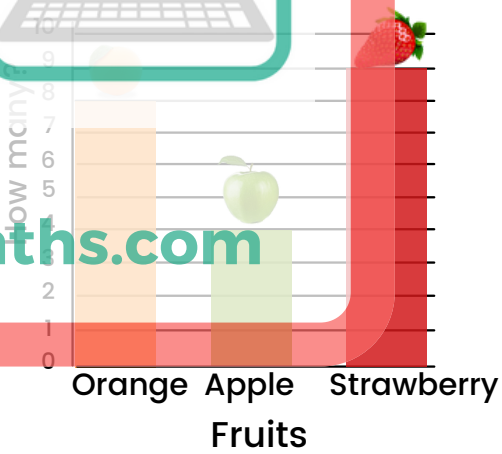

How many apples was sold?

PREVIEW

Gain unlimited access to a large collection of interactive digital and print Maths resources

If you are a member, please login to download this worksheet

If you are NOT a member, please sign up to gain complete access

www.skoolmaths.com

Name: Date:

Block Diagrams Activity Cards

Answer Key

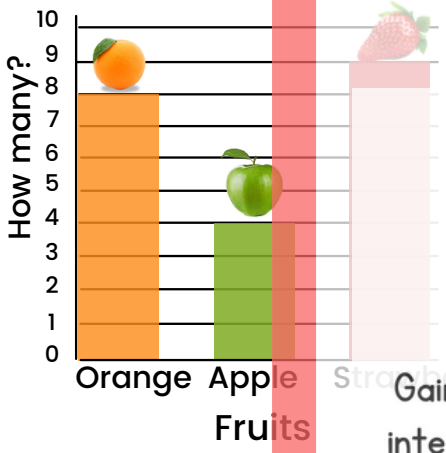

Which food got the least sale?

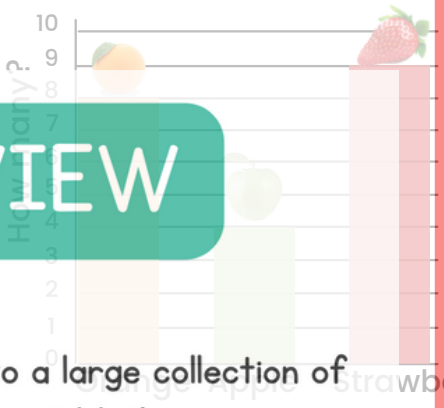

Which food got the most sale?

- Orange
- Apple
- Strawberry ✓

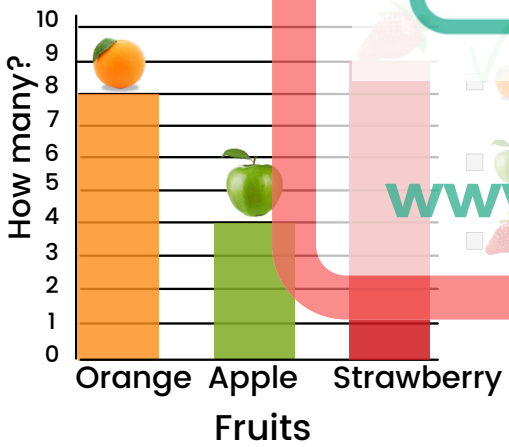

Which food got 8 sales?

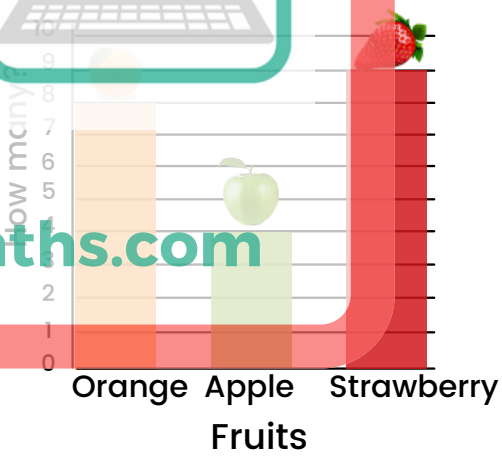

How many apples was sold?

PREVIEW
Gain unlimited access to a large collection of interactive digital and print Maths resources
If you are a member, please login to download this worksheet
If you are NOT a member, please sign up to gain complete access
www.skoolmaths.com

Skoolmaths

Name: Date:

Block Diagrams Activity Cards

Leslie was making a block diagram of the fruits sold in her store.

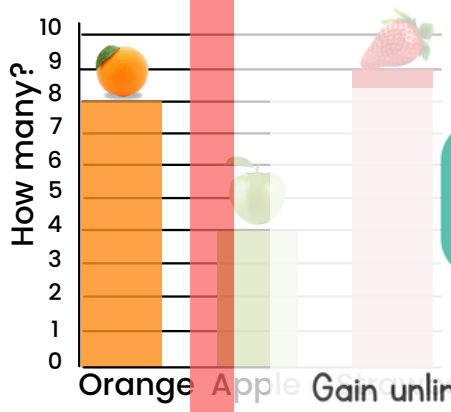

How many more oranges was sold than apples?

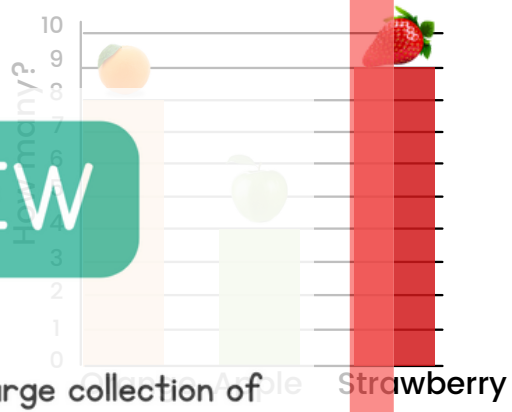

How many fruits was sold altogether?

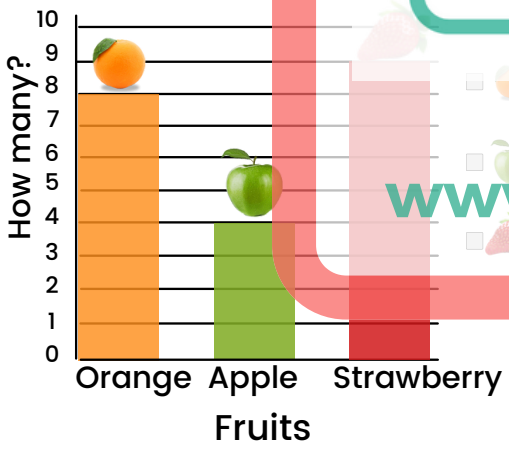

Did Leslie sell more strawberries or oranges?

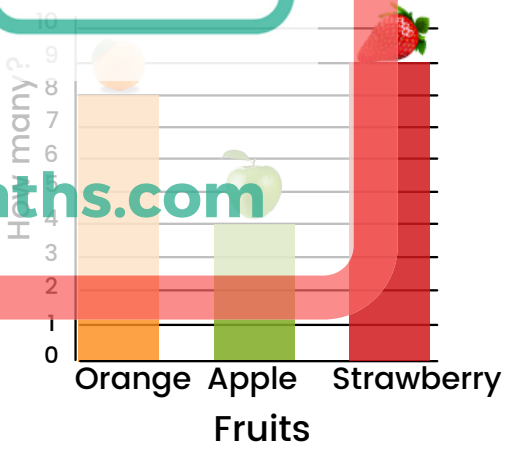

What is the total number of oranges and apples sold?

PREVIEW
Gain unlimited access to a large collection of interactive digital and print Maths resources
If you are a member, please login to download this worksheet
If you are NOT a member, please sign up to gain complete access
www.skoolmaths.com

Name: Date:

Block Diagrams Activity Cards

Answer Key

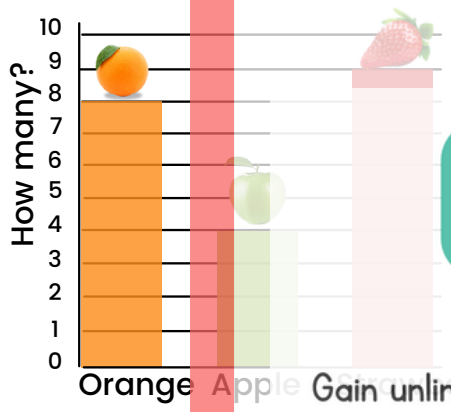

How many more oranges was sold than apples?

4

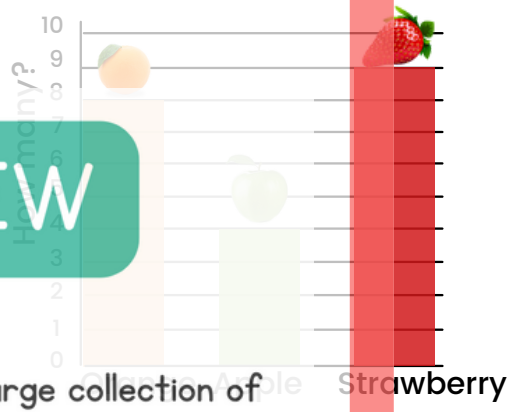

How many fruits was sold altogether?

21

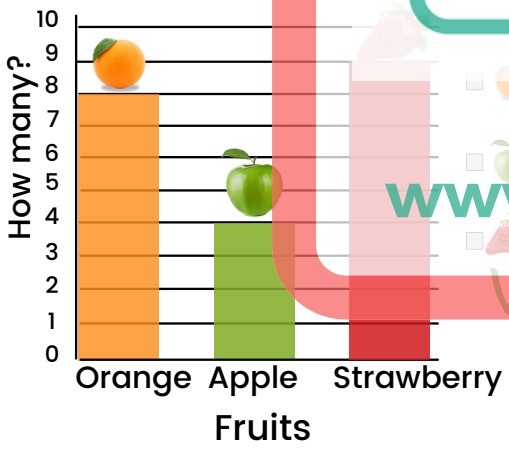

Did Leslie sell more strawberries or oranges?

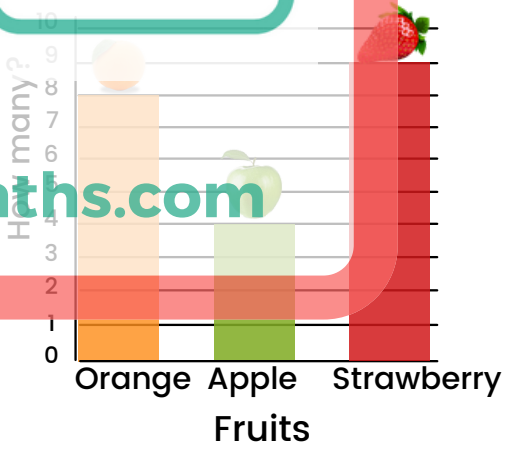

What is the total number of oranges and apples sold?

12

PREVIEW
Gain unlimited access to a large collection of interactive digital and print Maths resources
If you are a member, please login to download this worksheet
If you are NOT a member, please sign up to gain complete access
www.skoolmaths.com

Name: Date:

Block Diagrams Activity Cards

John was making a block diagram of the animals he saw at the farm.

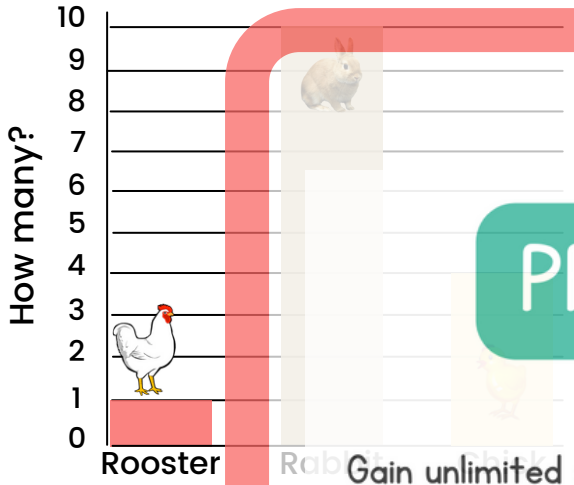

Did he see more roosters or chicks?

☐ Rooster

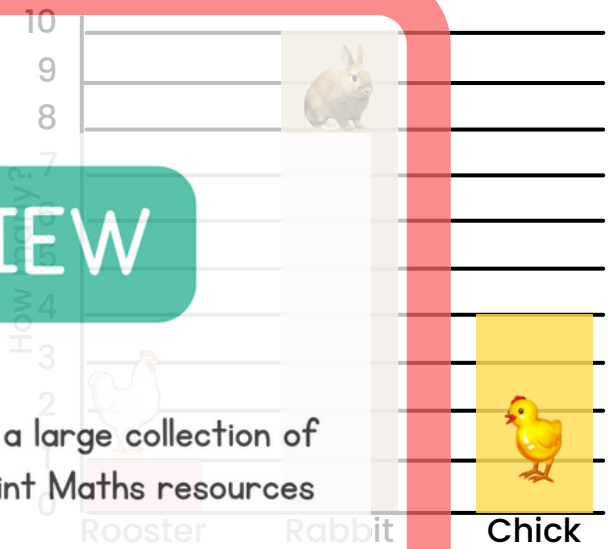

How many more chicks did he see than roosters?

☐

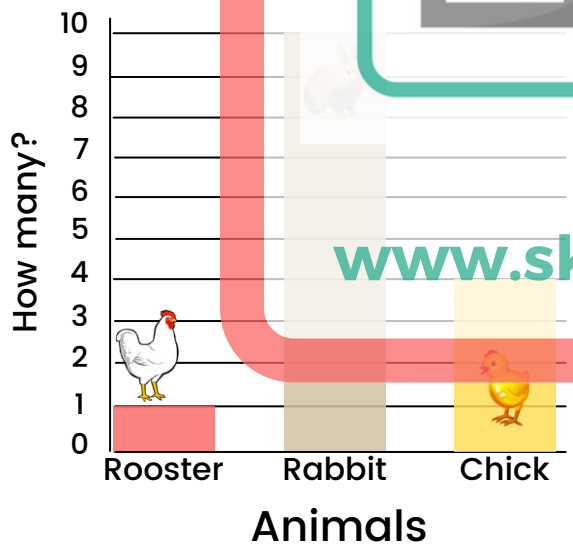

Which animal did he see most of?

☐ Rooster ☐ Chick ☐ Rabbit

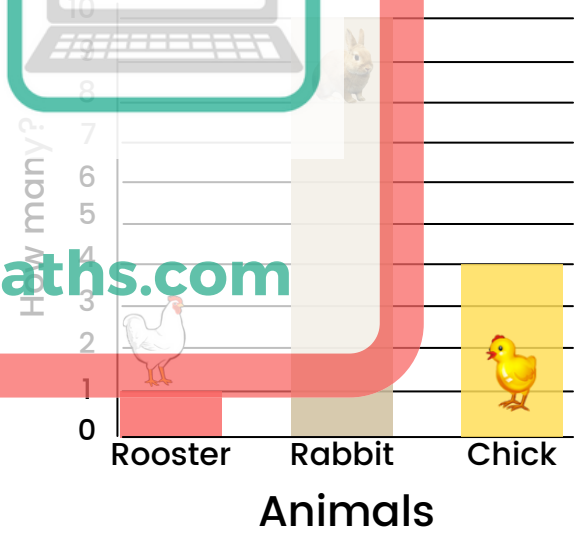

Which animal was seen the least?

☐ Rooster ☐ Chick ☐ Rabbit

PREVIEW
Gain unlimited access to a large collection of interactive digital and print Maths resources
If you are a member, please login to download this worksheet
If you are NOT a member, please sign up to gain complete access
www.skoolmaths.com

Name: Date:

Block Diagrams Activity Cards

Answer Key

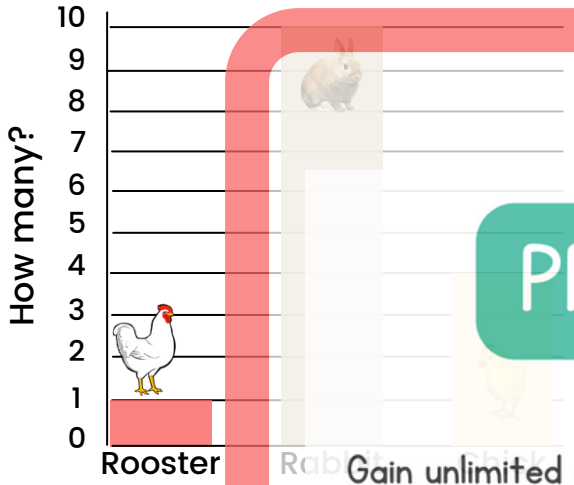

Did he see more roosters or chicks?

☐ Rooster

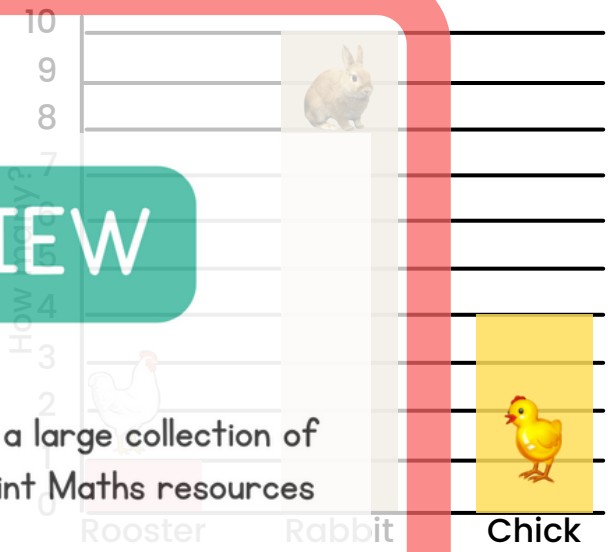

How many more chicks did he see than roosters?

3

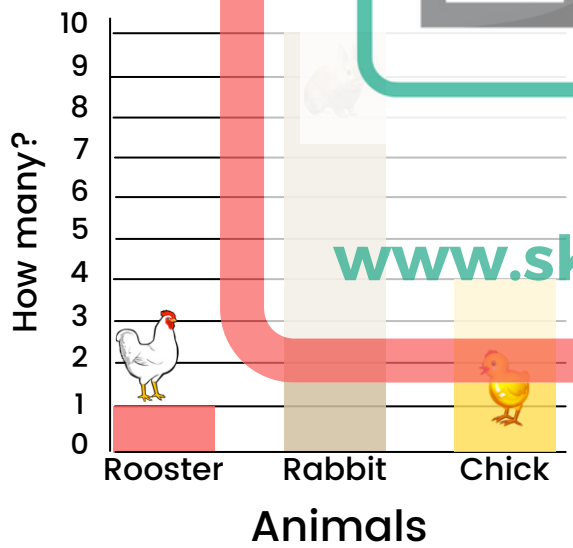

Which animal did he see most of?

☐ Rooster ☐ Chick ☑ Rabbit

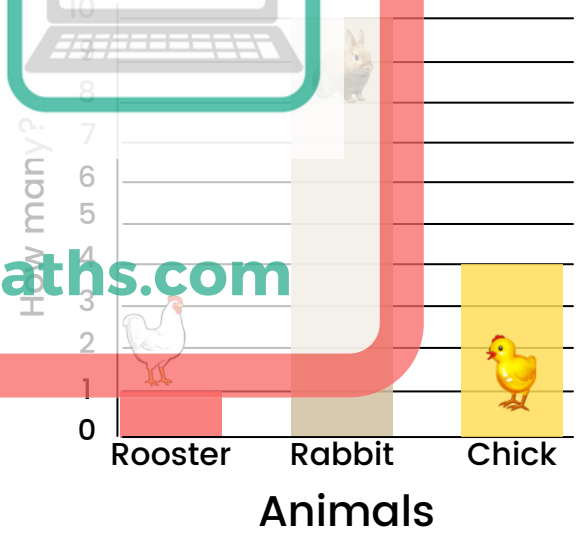

Which animal was seen the least?

☑ Rooster ☐ Chick ☐ Rabbit

PREVIEW
Gain unlimited access to a large collection of interactive digital and print Maths resources
If you are a member, please login to download this worksheet
If you are NOT a member, please sign up to gain complete access
www.skoolmaths.com

Name: Date:

Block Diagrams Activity Cards

John was making a block diagram of the animals he saw at the farm.

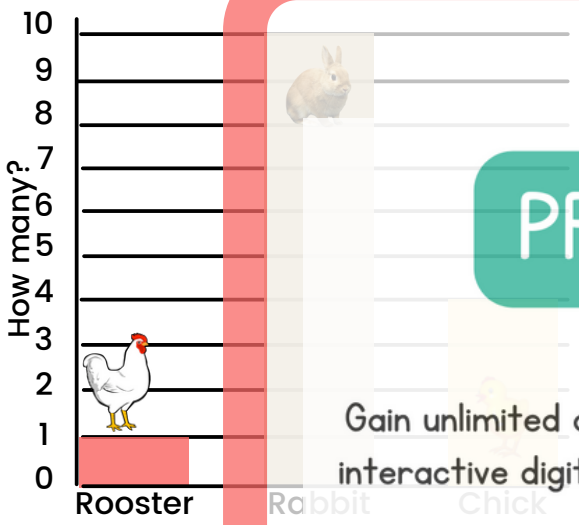

How many animals did he see altogether?

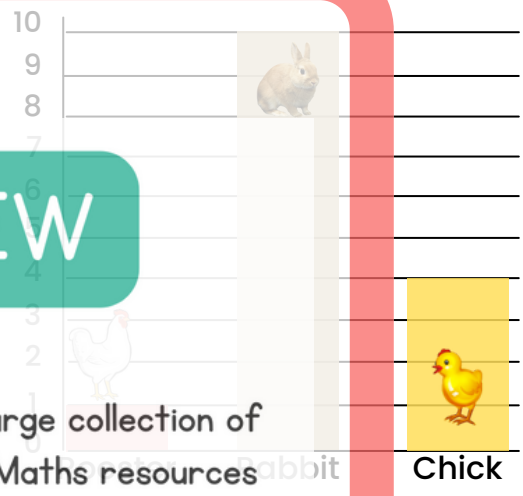

Did he see more roosters or rabbits?

☐ Rabbit

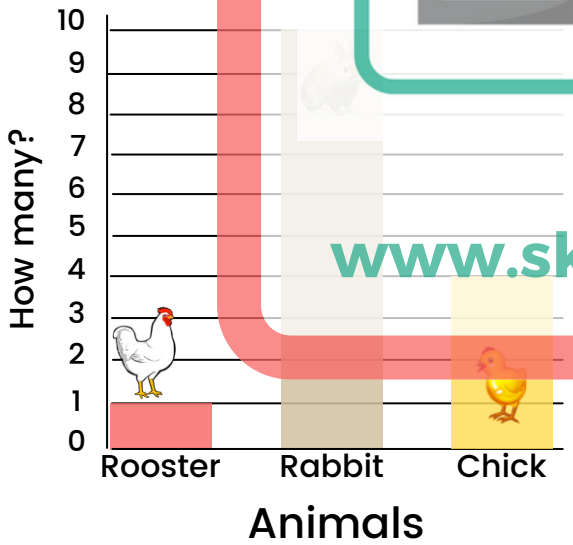

John saw 2 roosters. Is this diagram correct?

☐ Yes ☐ No

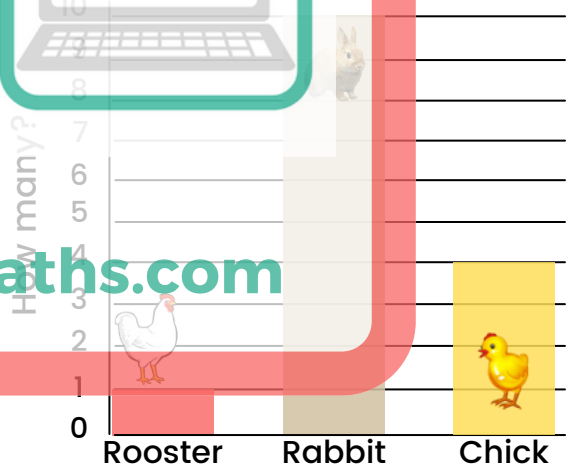

How many roosters did he see at the farm?

☐

PREVIEW
Gain unlimited access to a large collection of interactive digital and print Maths resources
If you are a member, please login to download this worksheet
If you are NOT a member, please sign up to gain complete access
www.skoolmaths.com

Name: Date:

Block Diagrams Activity Cards

Answer Key

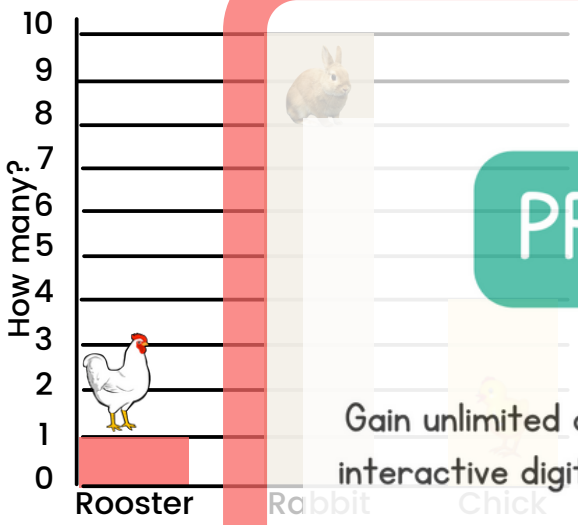

How many animals did he see altogether?

15

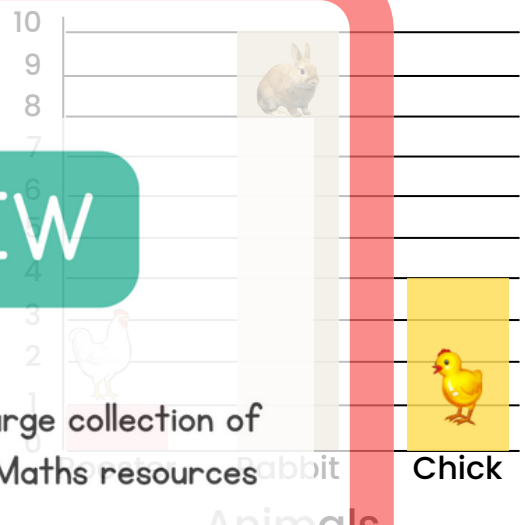

Did he see more roosters or rabbits?

☑ Rabbit

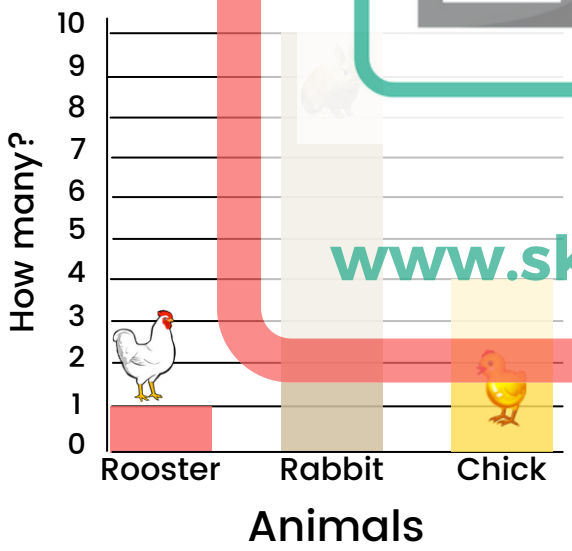

John saw 2 roosters. Is this diagram correct?

☐ Yes ☑ No

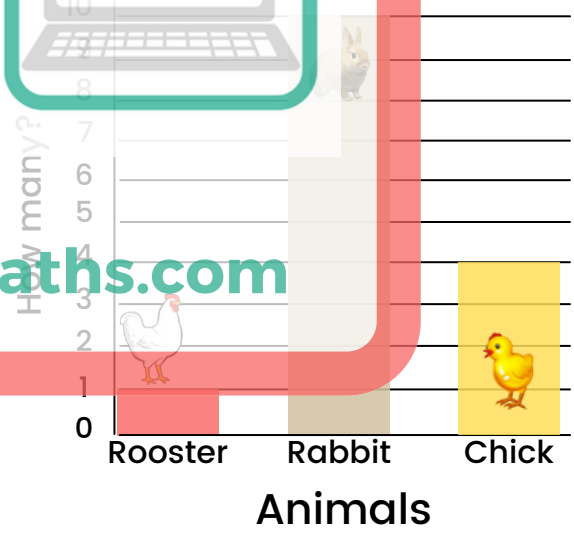

How many roosters did he see at the farm?

1

PREVIEW
Gain unlimited access to a large collection of interactive digital and print Maths resources
If you are a member, please login to download this worksheet
If you are NOT a member, please sign up to gain complete access
www.skoolmaths.com