Name: _____ Class: _____

Addition

Add the images and draw a line to match it to the correct answer.

PREVIEW

Gain unlimited access to a large collection of interactive digital and print Maths resources

NOT a member? please sign up to gain complete access

If you are a member, please login to download this worksheet

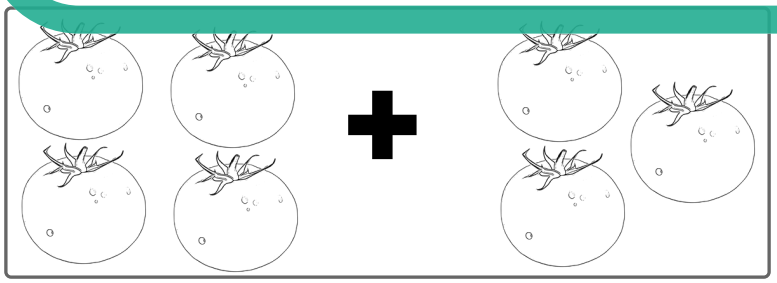

8

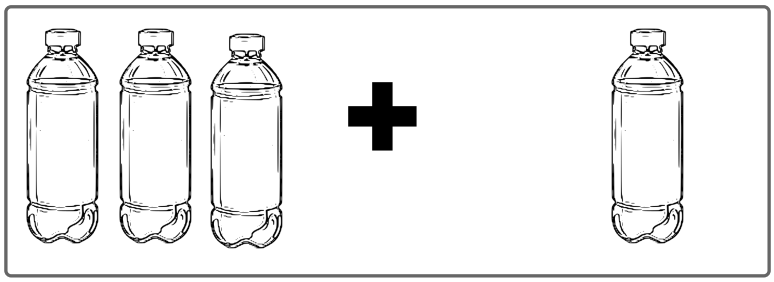

5

KEYS

Addition

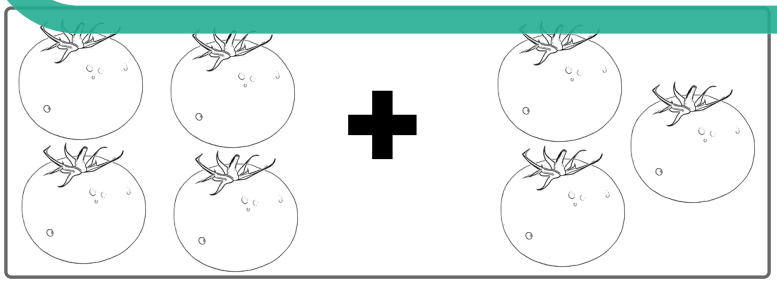

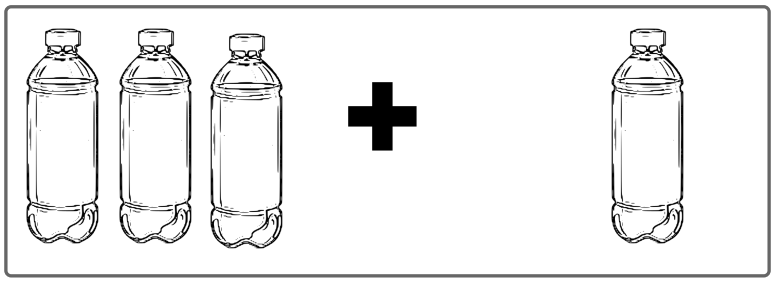

Add the images and draw a line to match it to the correct answer.

PREVIEW

Gain unlimited access to a large collection of interactive digital and print Maths resources

NOT a member? please sign up to gain complete access

If you are a member, please login to download this worksheet

8

5