Name: Date:

Square numbers and cube numbers

Use your knowldge of square and cube numbers to answer the following questions.

1

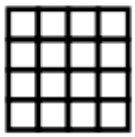

$4^2 = 4 \times 4$

2

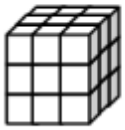

$3^3 = 3 \times 3 \times 3$

3

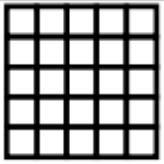

$5^2 = 5 \times 5$

4

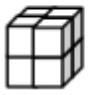

$2^3 = 2 \times 2 \times 2$

5

6^2

8

1^3

9

$9^2 - 3^3$

11

I squared a number an

What number did I star

2 metres wide.

of the lawn?

m²

13

Adam adds two square numbers.

His answer is 45.

Which numbers did he add?

and

14

Gabs thought of a number.

She cubed her number and got an answer of 1000.

Which number did she begin with?

PREVIEW

Gain unlimited access to a large collection of interactive digital and print Maths resources

If you are a member, please login to download this worksheet

If you are NOT a member, please sign up to gain complete access

www.skoolmaths.com

Name: Date:

Square numbers and cube numbers

Answers

1

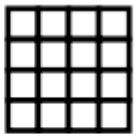

$4^2 = 4 \times 4$

16

2

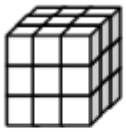

$3^3 = 3 \times 3 \times 3$

27

3

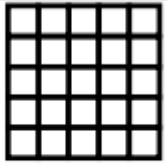

$5^2 = 5 \times 5$

25

4

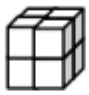

$2^3 = 2 \times 2 \times 2$

8

5

6^2

36

6

7

8

1^3

1

9

$9^2 - 3^3$

4

11

I squared a number an

What number did I sta

7

2 metres wide.

of the lawn?

144 m^2

13

Adam adds two square numbers.

His answer is 45.

Which numbers did he add?

36 and **9**

14

Gabs thought of a number.

She cubed her number and got an answer of 1000.

Which number did she begin with?

10

PREVIEW

Gain unlimited access to a large collection of interactive digital and print Maths resources

If you are a member, please login to download this worksheet

If you are NOT a member, please sign up to gain complete access

www.skoolmaths.com