Name: _____ Date: _____

ISOMETRIC DRAWINGS

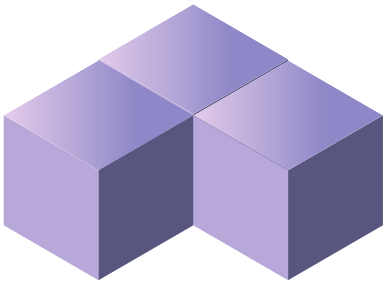

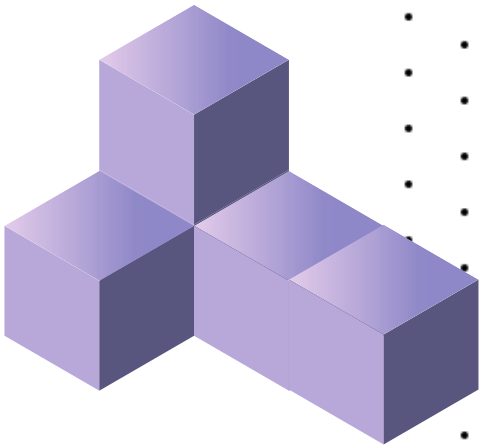

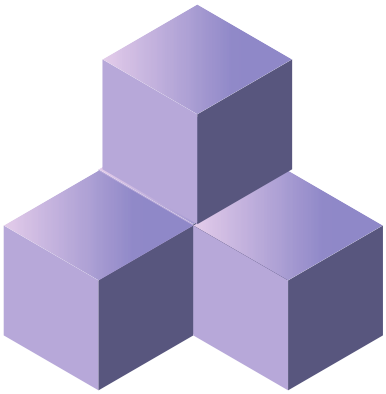

Draw the following blocks on the Isometric graphs provided under it.

ISOMETRIC DRAWINGS

Answers

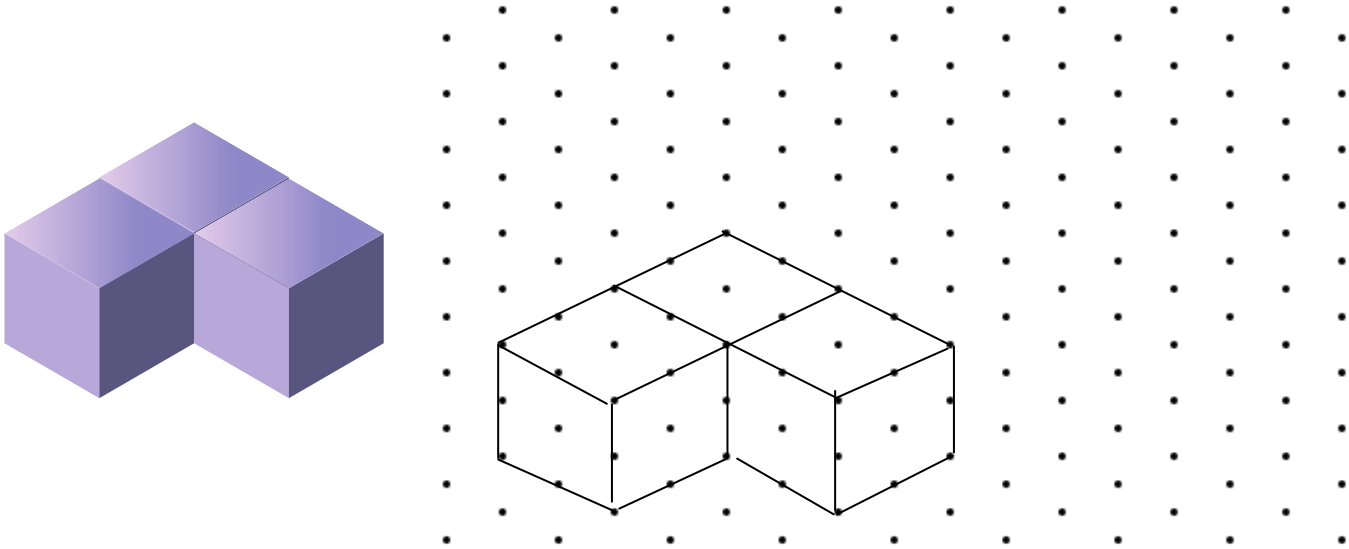

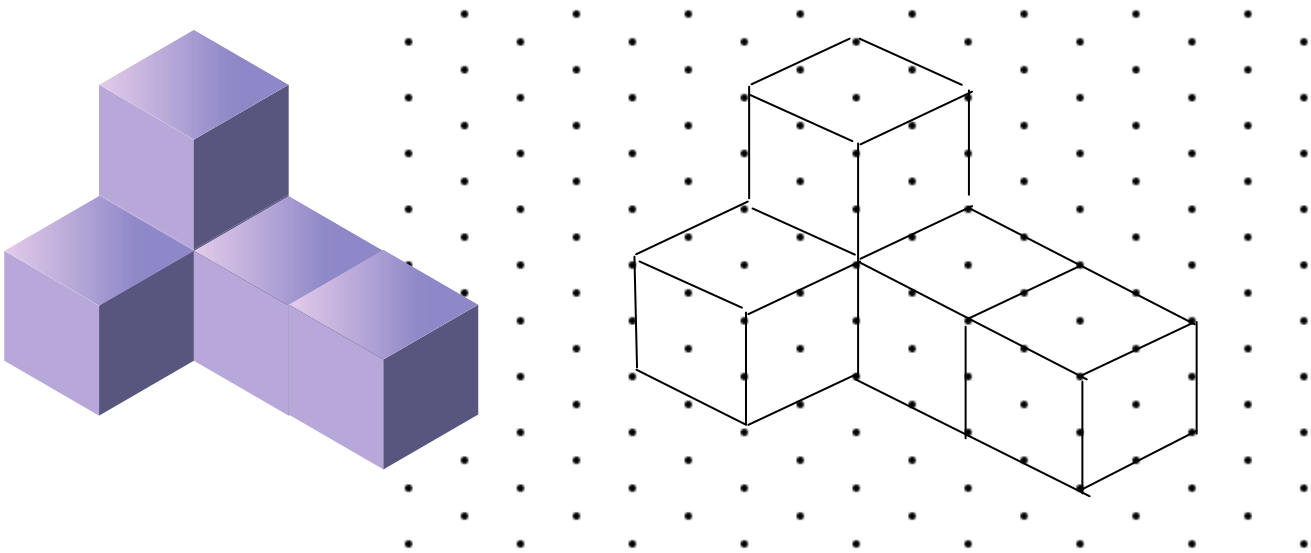

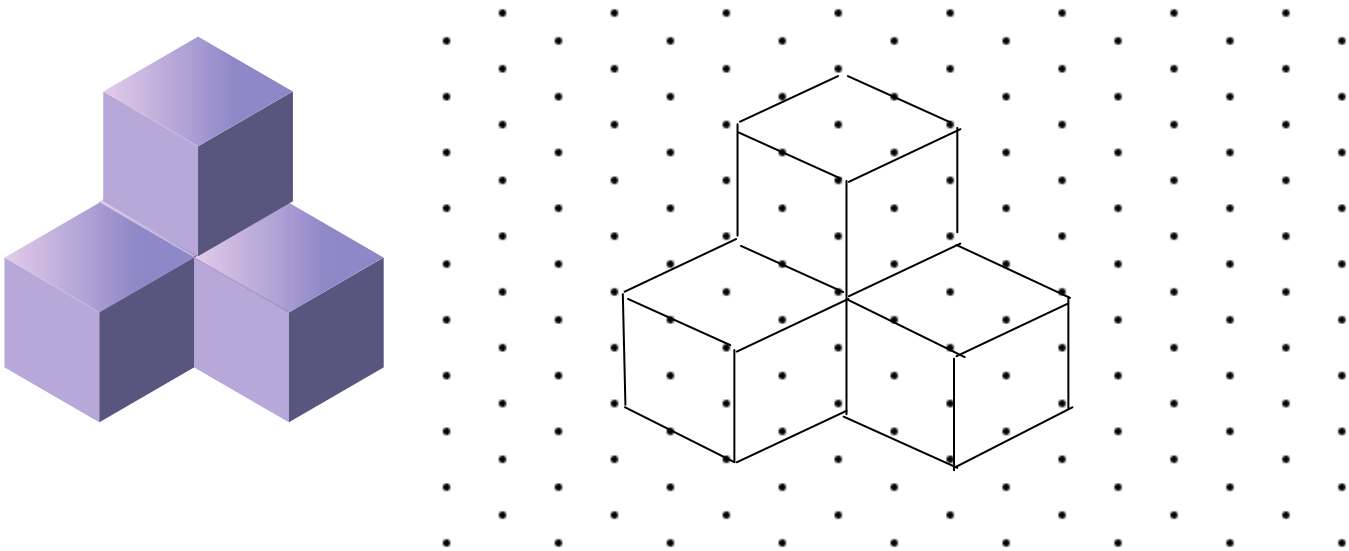