Name: Date:

Sequence of Patterns

For each of these sequence of patterns, draw the next two shapes and find the next 3 numbers in the sequence:

1.

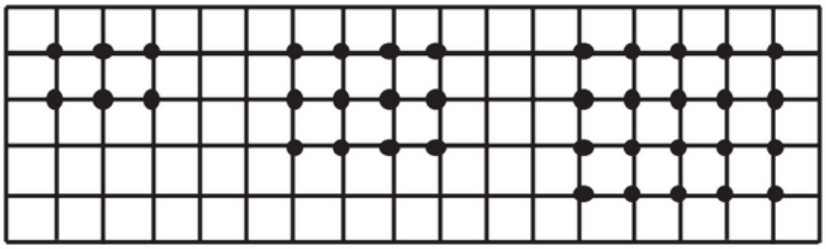

6, 12, 20, _ _ _, _ _ _, _ _ _

2.

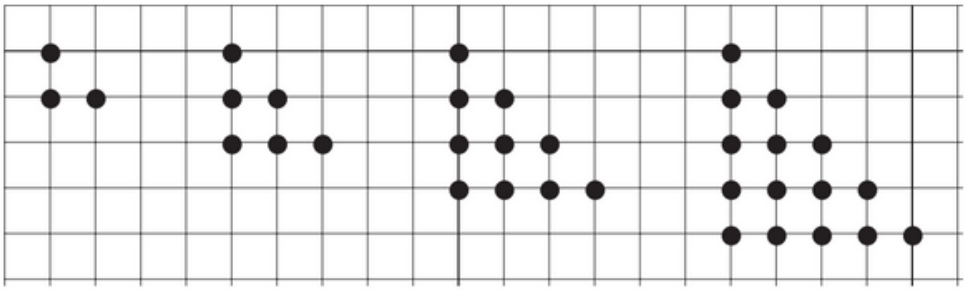

3, 6, 10, 15, _ _ _, _ _ _, _ _ _

3.

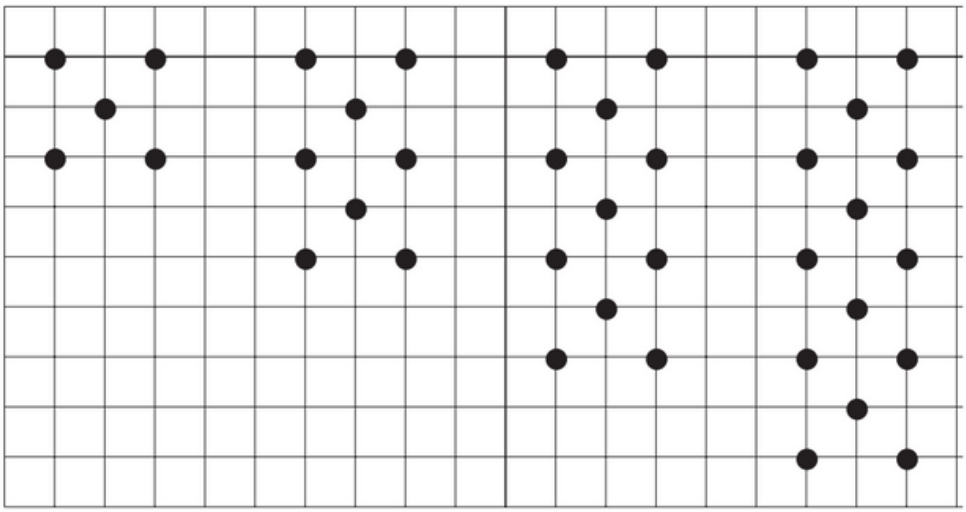

5, 8, 11, 14, _ _ _, _ _ _, _ _ _

4.

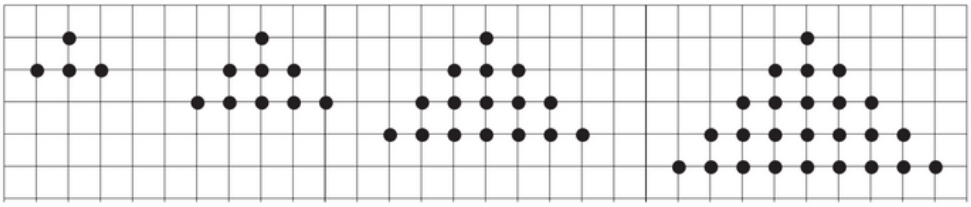

4, 9, 16, 25, _ _ _, _ _ _, _ _ _

Answers

Sequence of Patterns

For each of these sequence of patterns, draw the next two shapes and find the next 3 numbers in the sequence:

1.

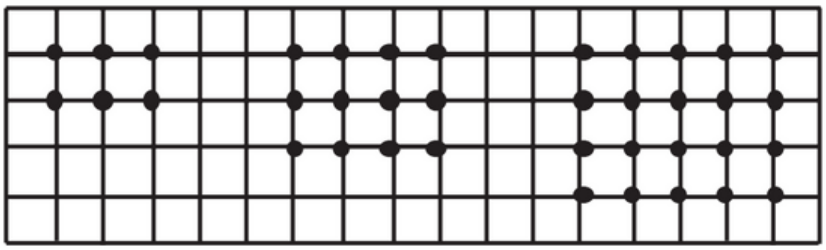

6, 12, 20, 30, 42, 56

2.

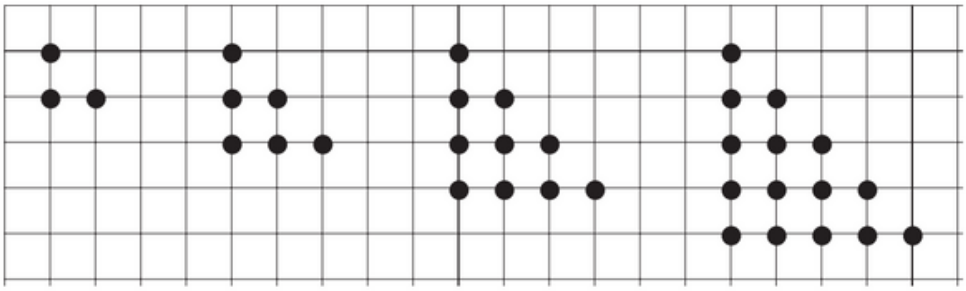

3, 6, 10, 15, 21, 28, 36

3.

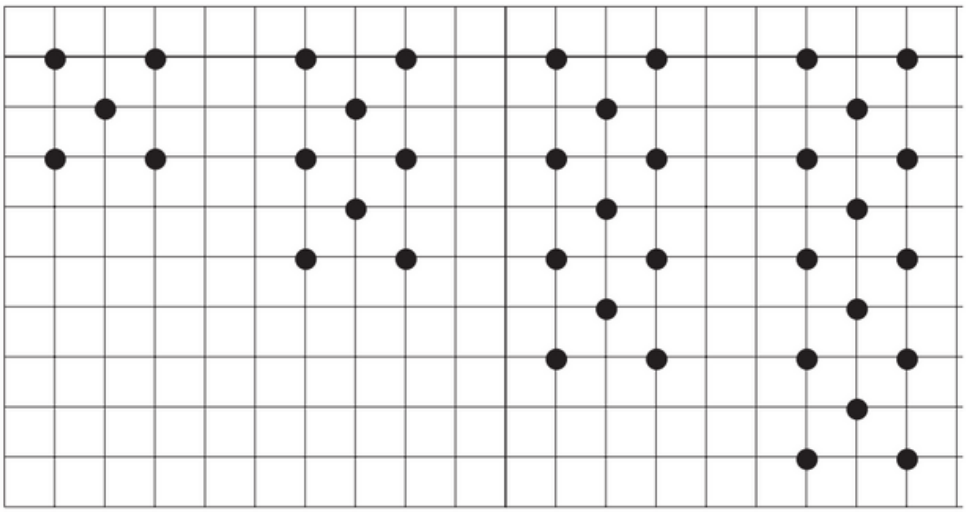

5, 8, 11, 14, 17, 20, 23

4.

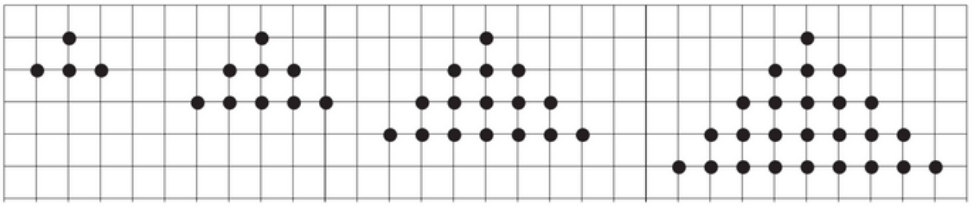

4, 9, 16, 25, 36, 49, 64