Name: _____ Date: _____

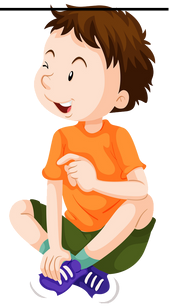

How much?

Calculate the total amounts of money in each row and write the amount in the box.

1. 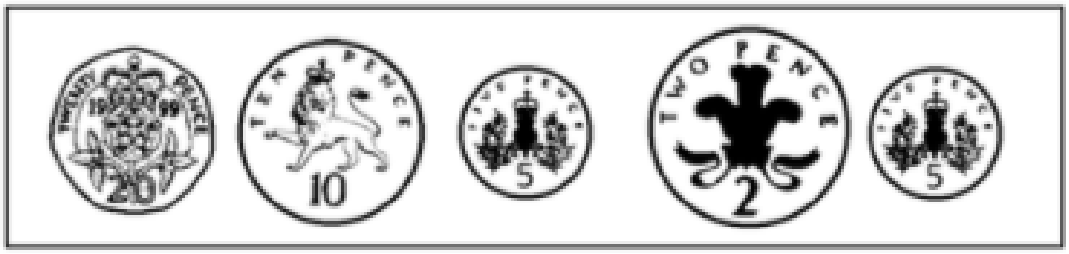

2. 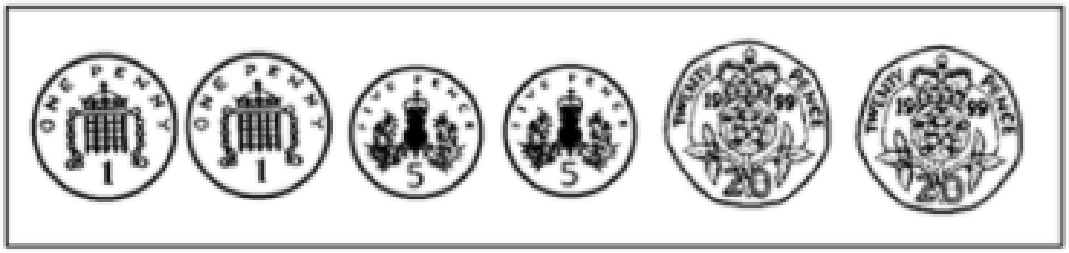

3. 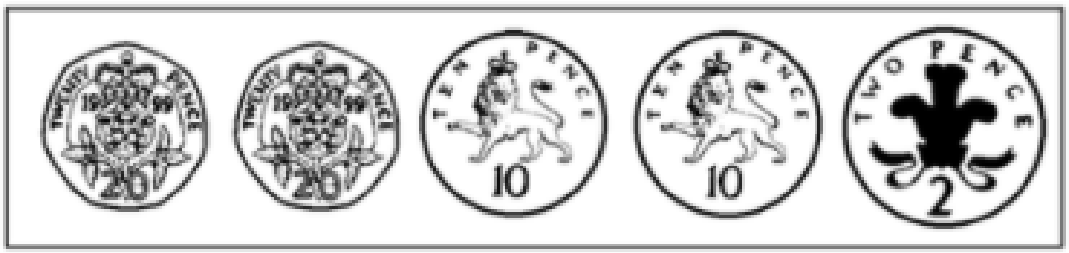

4. 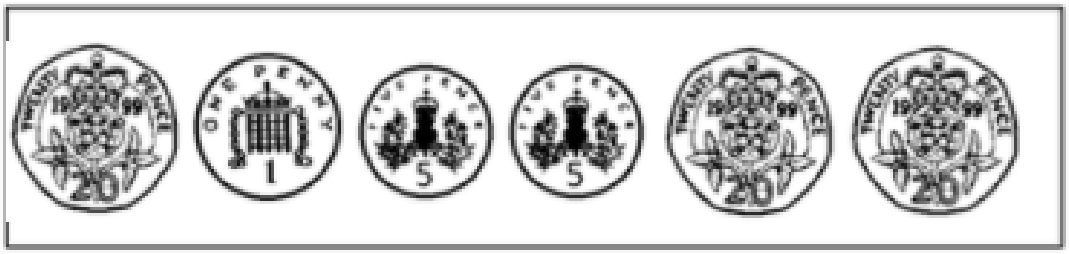

5. 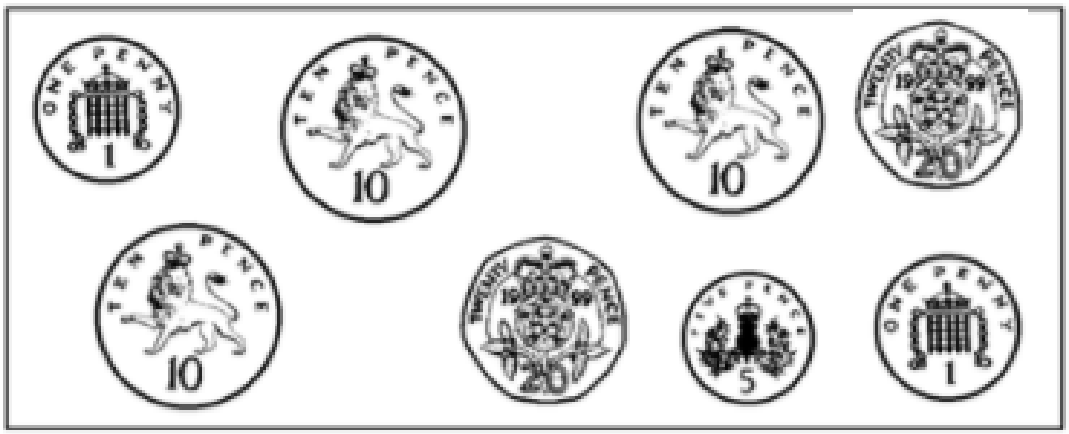

Name: _____ Date: _____

POUNDS AND PENCE

Calculate the total amounts of money in each jar, and colour-in the coins and notes.

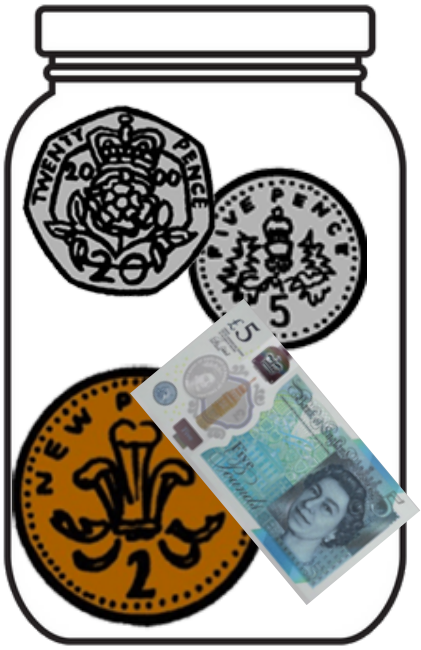

£ _____

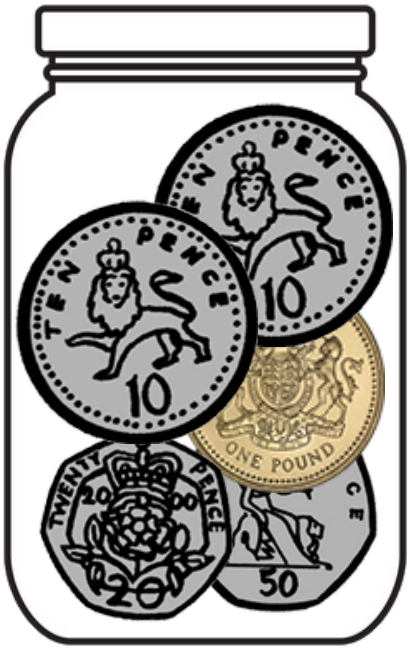

£ _____

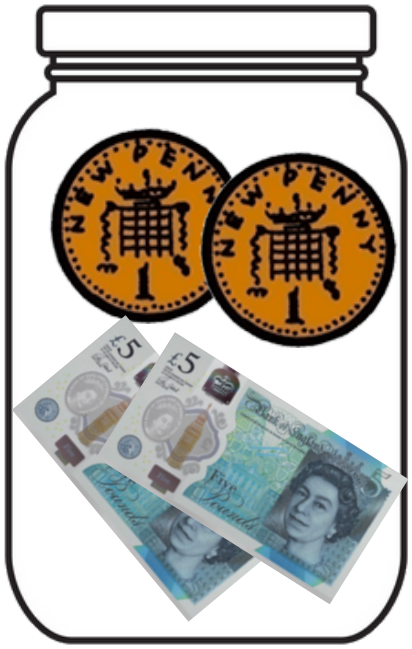

£ _____

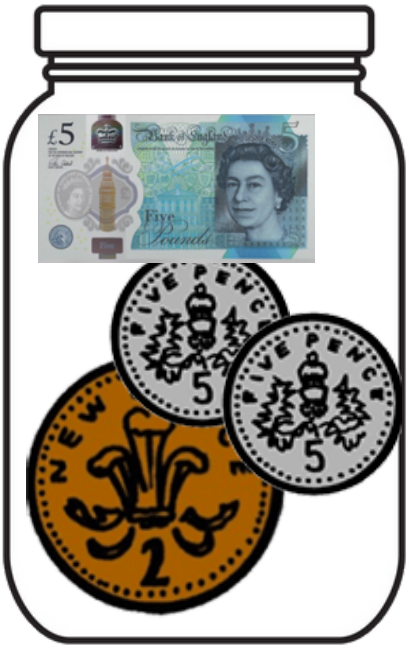

£ _____

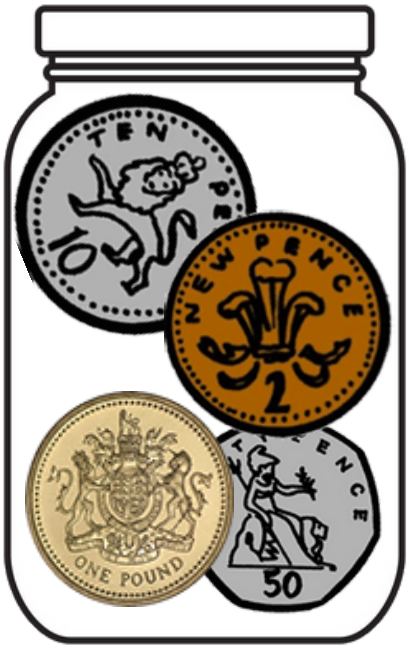

£ _____

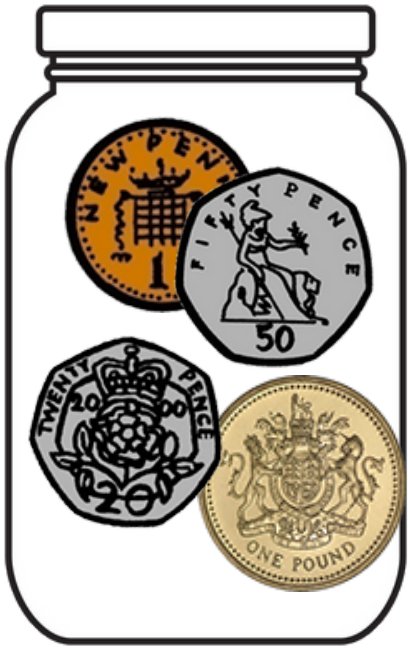

£ _____